Farm addition

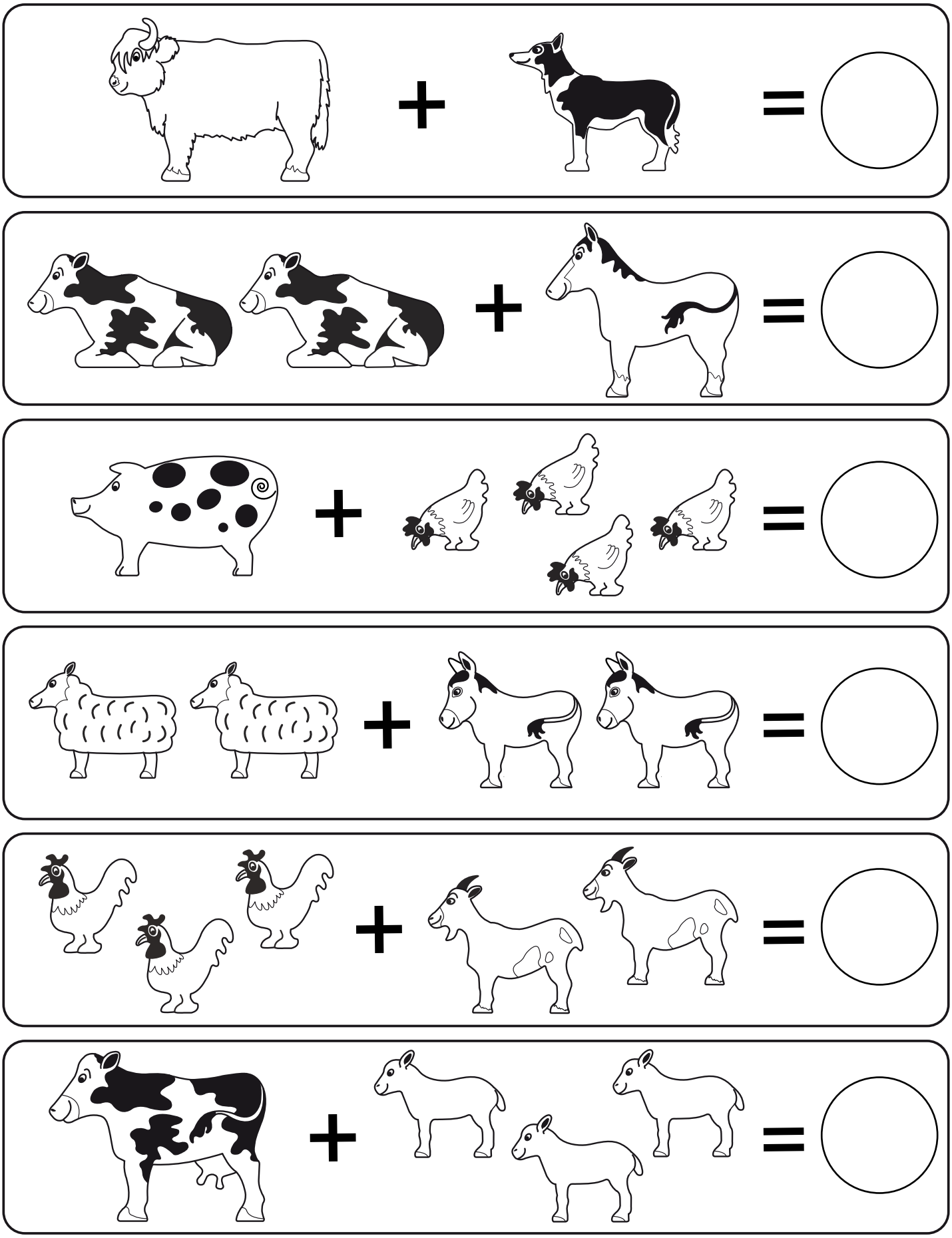

Write the answer in the circle.

© copyright Lanka Kade (UK) Ltd. 2020

Farm - count to 10

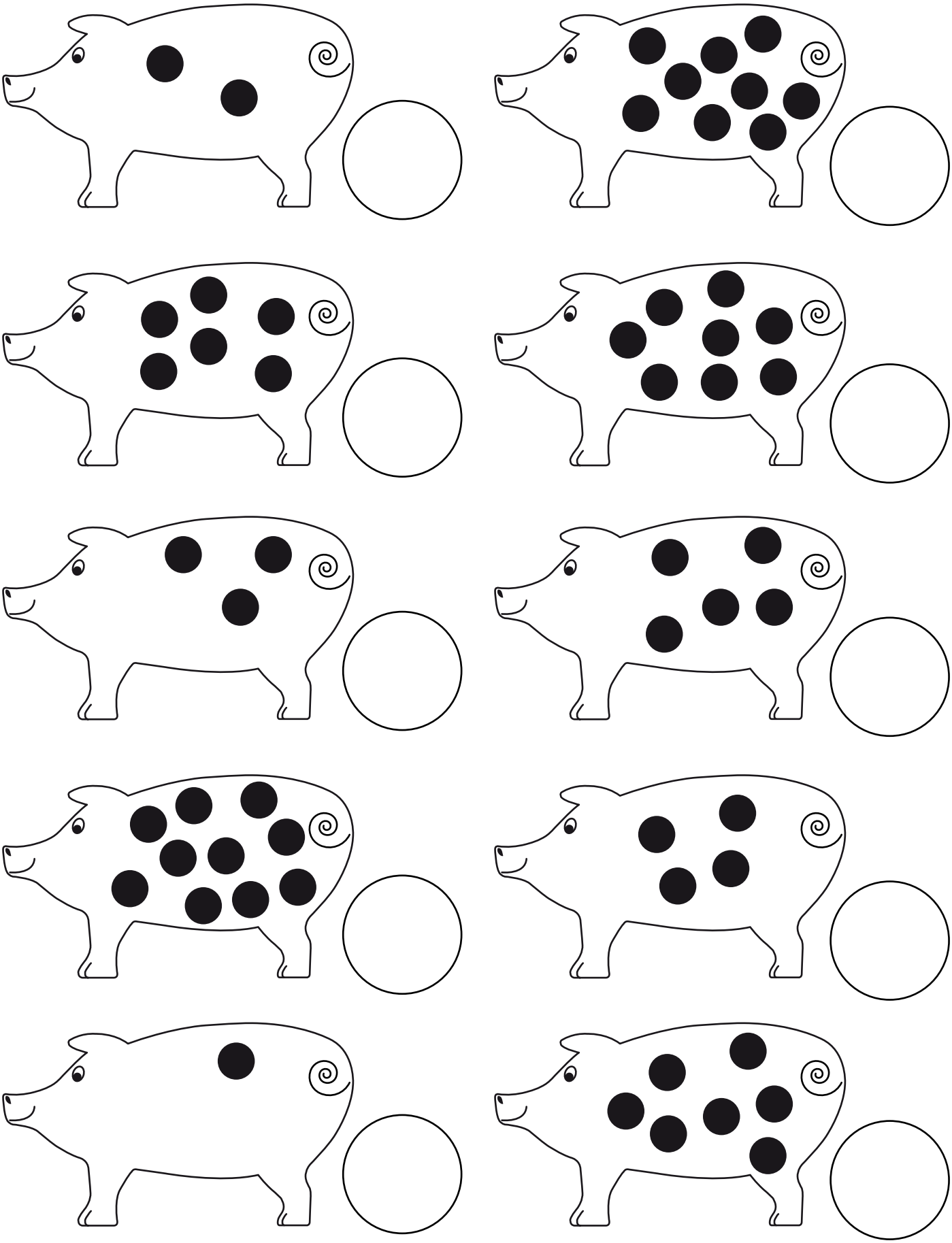

Can you count the spots on each pig?
Write the answer in the circle.

© copyright Lanka Kade (UK) Ltd. 2020

Farm - animal word match

Can you match the animals with their names?

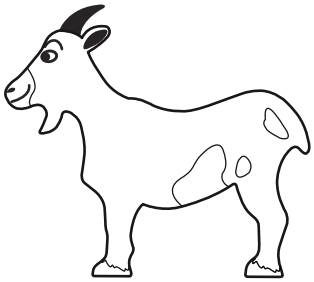

sheep

_ _ _ _ _

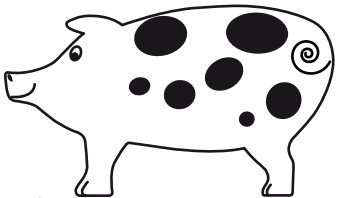

hen

_ _ _

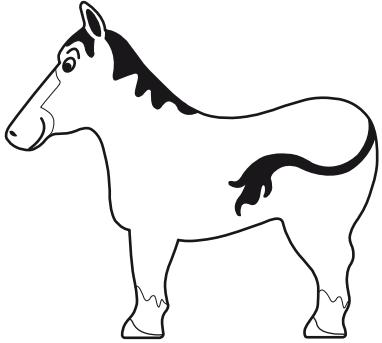

goat

_ _ _ _

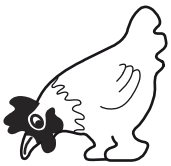

pig

_ _ _

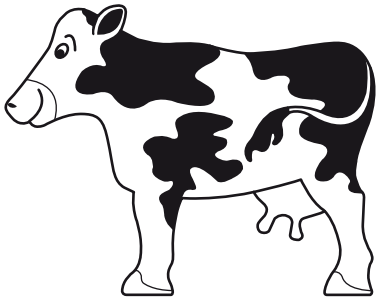

horse

_ _ _ _ _

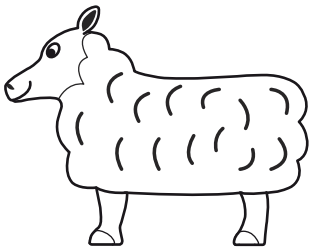

cow

_ _ _

© copyright Lanka Kade (UK) Ltd. 2020

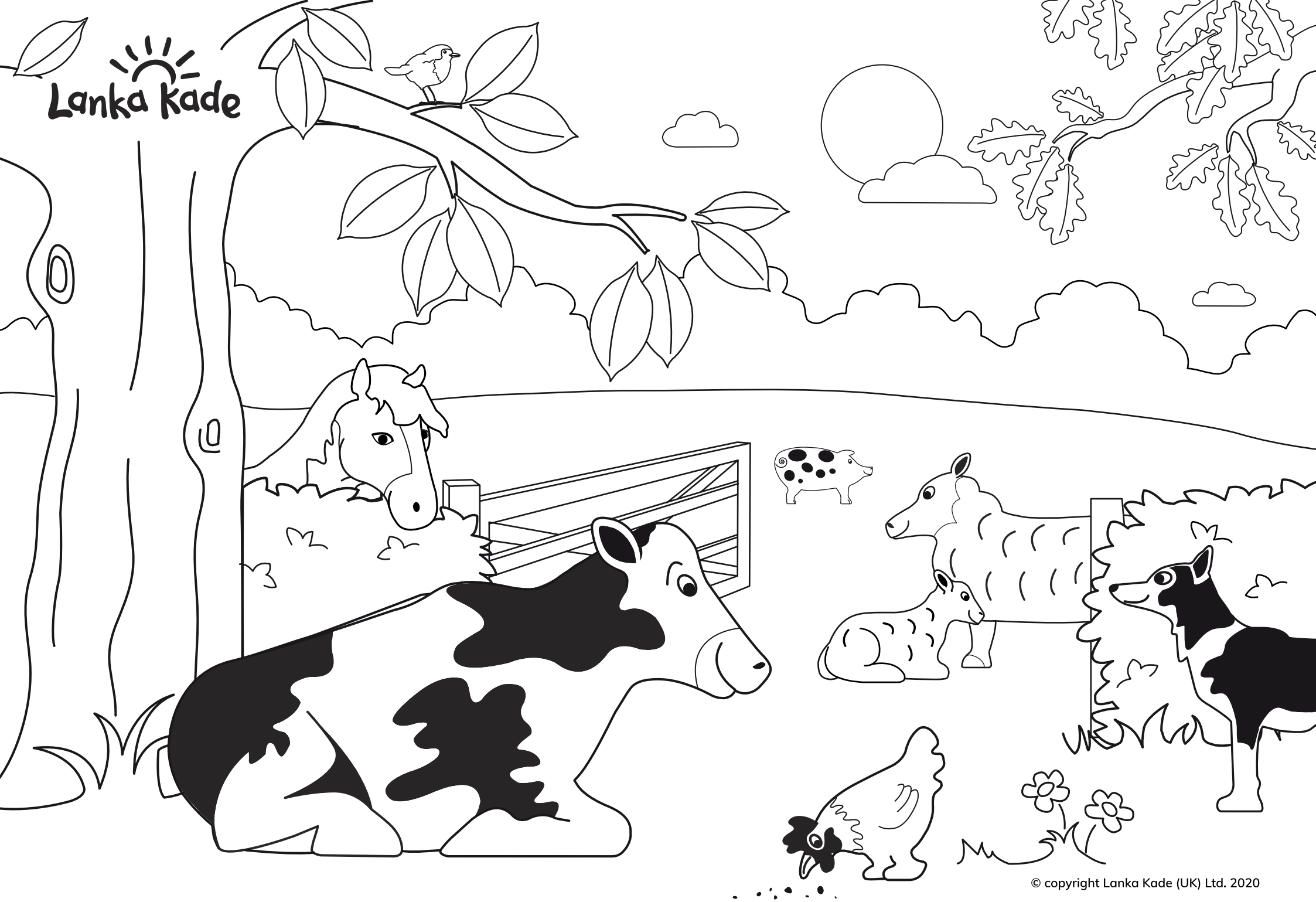

© copyright Lanka Kade (UK) Ltd. 2020

Farm dot to dot

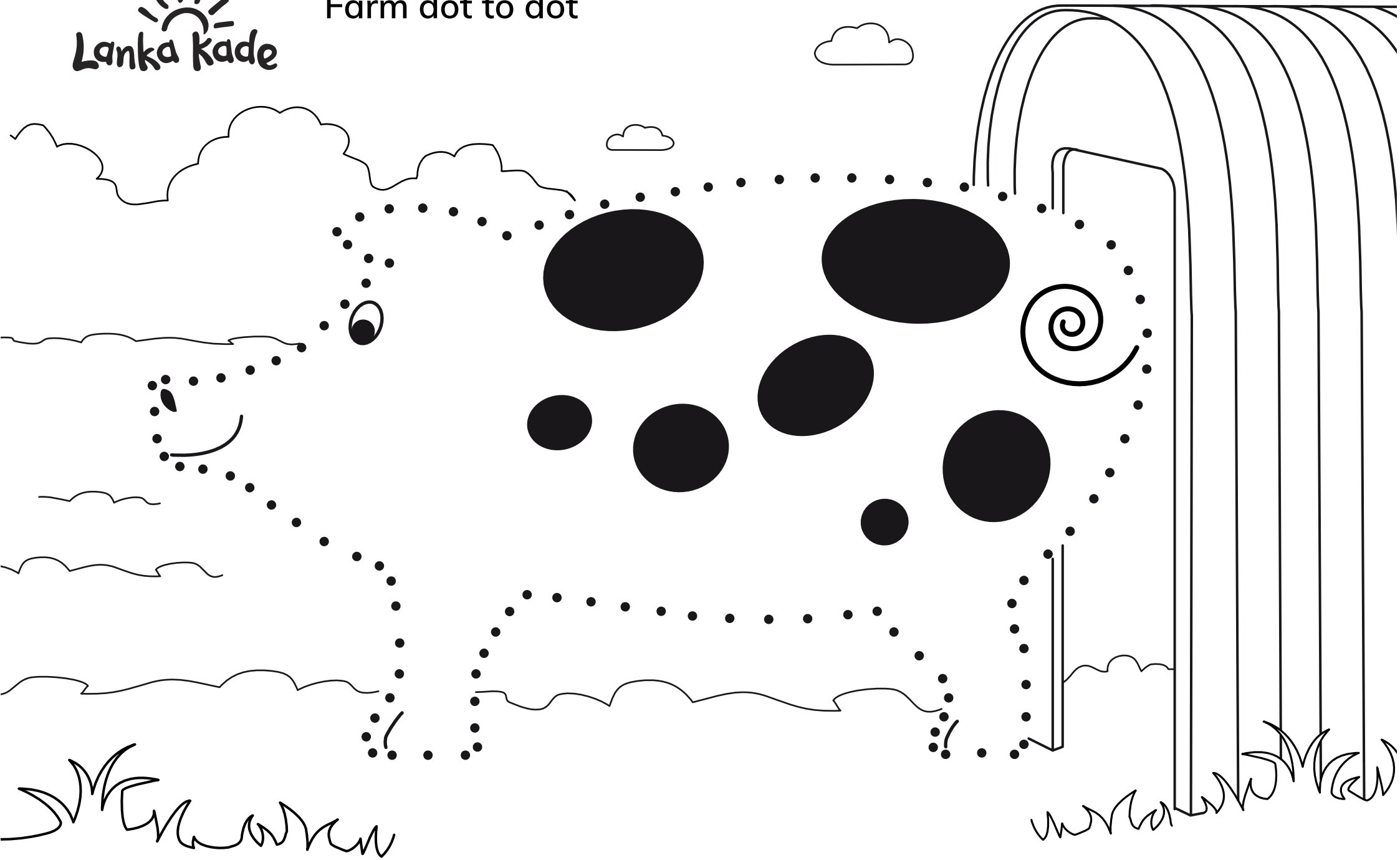

© copyright Lanka Kade (UK) Ltd. 2020

Farm - write a story

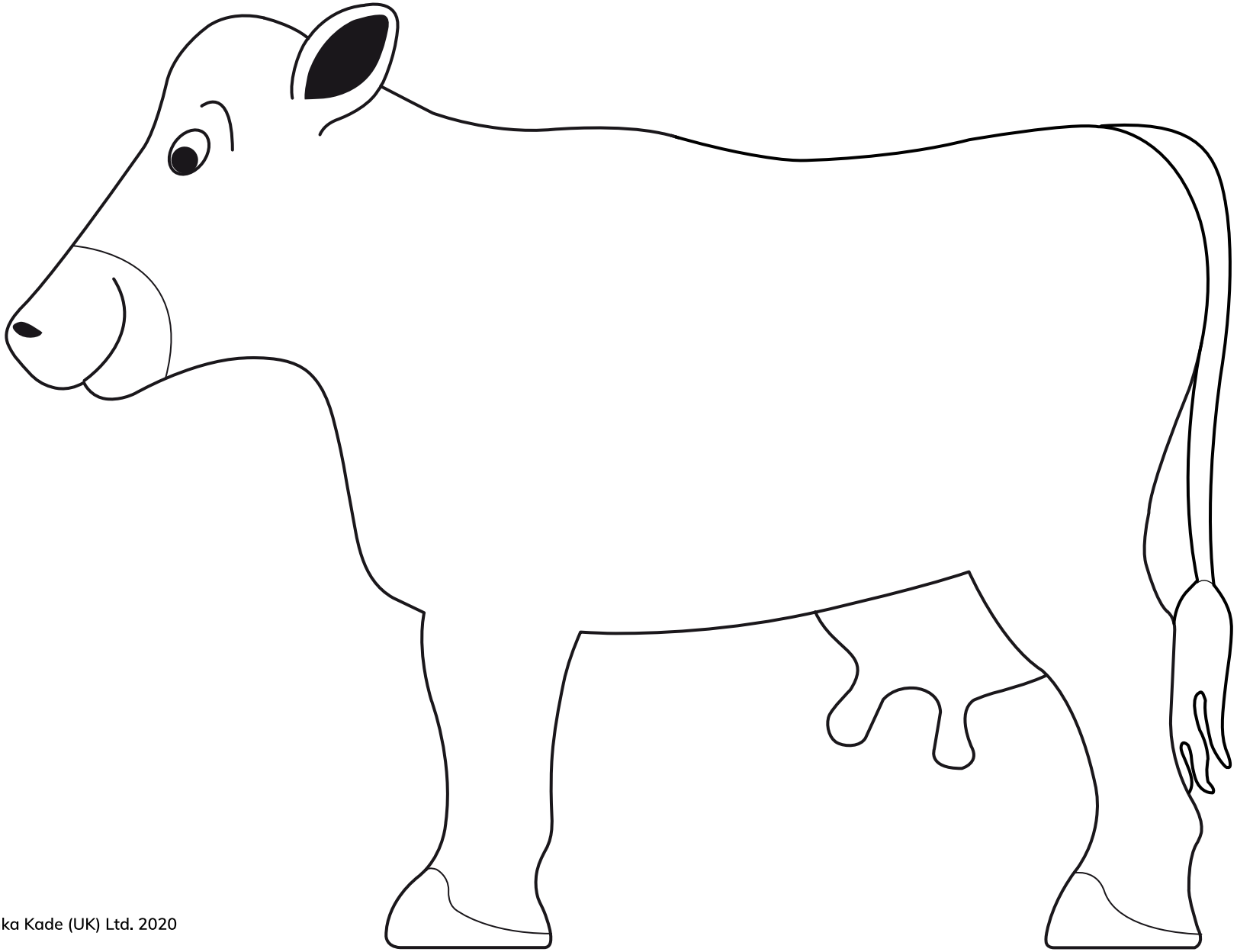

© copyright Lanka Kade (UK) Ltd. 2020